AQA

Please write clearly in block capitals.

Centre number | | | | | | Candidate number | | | | |

Surname _____

Forename(s) _____

Candidate signature _____

GCSE MATHEMATICS

Model Solutions

H

Higher Tier Paper 1 Non-Calculator

Thursday 2 November 2017 Morning Time allowed: 1 hour 30 minutes

Materials

For this paper you must have:
- mathematical instruments

You must **not** use a calculator.

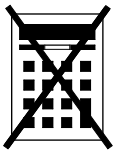

Instructions

- Use black ink or black ball-point pen. Draw diagrams in pencil.
- Answer **all** questions.
- You must answer the questions in the spaces provided. Do not write outside the box around each page or on blank pages.
- Do all rough work in this book. Cross through any work you do not want to be marked.

Information

- The marks for questions are shown in brackets.
- The maximum mark for this paper is 80.
- You may ask for more answer paper, graph paper and tracing paper. These must be tagged securely to this answer book.

Advice

- In all calculations, show clearly how you work out your answer.

For Examiner's Use	
Pages	Mark
2–3	
4–5	
6–7	
8–9	
10–11	
12–13	
14–15	
16–17	
18–19	
20–21	
22–23	
24–25	
26–27	
TOTAL	

N 0 V 1 7 8 3 0 0 1 H 0 1

IB/M/Nov17/E10

8300/1H

Do not write outside the box

Answer **all** questions in the spaces provided

1 Work out $\sqrt{2^6 + 6^2}$

Circle your answer.

$\sqrt{2^6+6^2} = \sqrt{64+36} = \sqrt{100} = 10$

[1 mark]

10 14 50 100

2 What is 800 million in standard form?

Circle your answer.

million → 10^6 800×10^6

$= 8 \times 10^8$

[1 mark]

800×10^6 8×10^8 8×10^9 0.8×10^{10}

3 Circle the expression that is equivalent to $(4a^5)^2$

$4^2 \times (a^5)^2$

$= 16a^{10}$

[1 mark]

$16a^{10}$ $16a^7$ $8a^{10}$ $8a^7$

Do not write outside the box

4 $y = \frac{10}{x}$

$y = \frac{10}{2x} = \frac{5}{x}$ so the value of y is halved.

If the value of x doubles, what happens to the value of y?

Circle your answer.

[1 mark]

÷ 2 × 2 ÷ 5 × 5

5 (a) Factorise $x^2 - 100$

$a^2 - b^2 = (a+b)(a-b)$

[1 mark]

$x^2 - 100 = (x+10)(x-10)$

Answer $(x+10)(x-10)$

5 (b) Solve $7x + 6 > 1 + 2x$

[2 marks]

$7x + 6 > 1 + 2x$

$7x - 2x > 1 - 6$

$5x > -5$

$x > -1$

Answer $x > -1$

7

Turn over ▶

Do not write outside the box

6 Work out the value of $\left(\sqrt{3}\right)^2 \times \left(\sqrt{2}\right)^2$

[2 marks]

$\left(\sqrt{3}\right)^2 \times \left(\sqrt{2}\right)^2$

$3 \times 2 = 6$

Answer 6

7

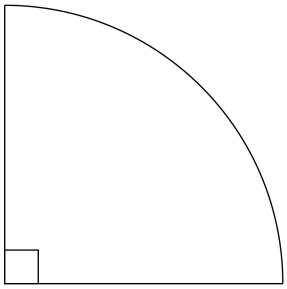

Here is a quarter circle of radius 6 cm

area of a full circle = πr^2

6 cm

Not drawn accurately

Work out the area of the quarter circle.

Give your answer in terms of π.

[2 marks]

area of quarter circle $= \frac{1}{4} \times \pi \times 6^2$

$= 9\pi \text{ cm}^2$

Answer 9π cm^2

Do not write outside the box

8 Three **whole** numbers are each rounded to the nearest 10

The sum of the rounded numbers is 70

Work out the **maximum** possible sum for the original three numbers.

[2 marks]

each number must have units digits 4, from units of original digits: $4 \times 3 = 12$

$70 + 12 = 82$

So, 82 is the maximum possible sum for the first 3 numbers.

Answer 82

9 Circle the expression for the range of n consecutive integers.

n consecutive integars : $1, 2, 3 \cdots, n$ **[1 mark]**

$\frac{n+1}{2}$ $\quad$ $n - 1$ $\quad$ n $\quad$ $n + 1$

range = largest value − smallest value

Turn over for the next question

7

Do not write outside the box

10

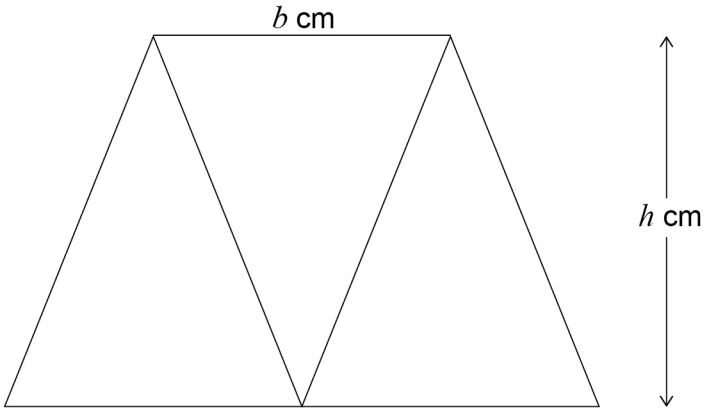

Three identical isosceles triangles are joined to make this trapezium.

Each triangle has base b cm and perpendicular height h cm

Not drawn accurately

10 (a) Work out an expression, in terms of b and h, for the area of the trapezium.

Give your answer in its simplest form.

[2 marks]

area of trapezium = 3 × area of triangle

area of triangle = $\frac{\text{base} \times \text{height}}{2}$

area of trapezium = $3 \times \frac{bh}{2} = \frac{3bh}{2}$

Answer $\frac{3bh}{2}$ cm^2

Do not write outside the box

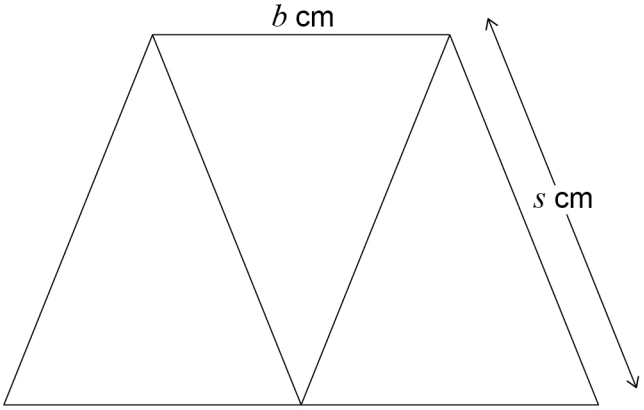

10 (b) This diagram shows the same trapezium.

Not drawn accurately

$b : s = 2 : 3$

Work out an expression, in terms of b, for the perimeter of the trapezium.

[2 marks]

perimeter $= b + s + 2b + s = 3b + 2s$ ①

as $b : s = 2 : 3$

$3b = 2s$ ②

put ② into ① perimeter $= 3b + 3b$

$= 6b$ cm

Answer $6b$ cm

Turn over for the next question

4

Do not write outside the box

11

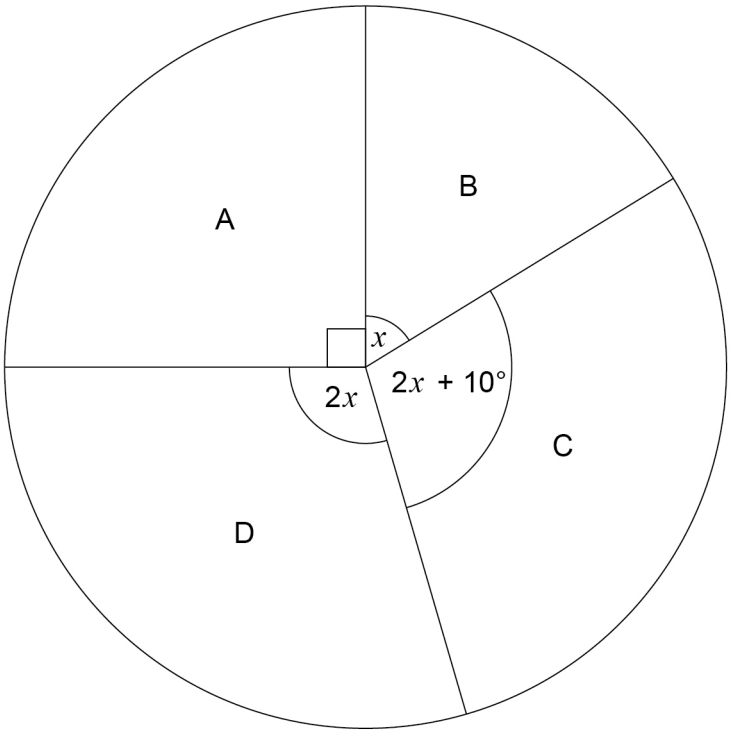

The four candidates in an election were A, B, C and D.

The pie chart shows the proportion of votes for each candidate.

Proportion of votes

Not drawn accurately

Work out the probability that a person who voted, chosen at random, voted for C.

[4 marks]

$360 = 90 + x + 2x + 10 + 2x$

$360 = (90+10) + (x+2x+2x)$

$360 = 100 + 5x$

$260 = 5x$

$x = 52$

probability of C $= \frac{2x+10}{360}$

$= \frac{114}{360}$

Answer $\frac{114}{360}$

Do not write outside the box

12 Use approximations to 1 significant figure to estimate the value of

$$\frac{0.526 \times 39.6^2}{\sqrt{97.65}}$$

You **must** show your working.

[3 marks]

$0.526 = 0.5$ (1.s.f)

$39.6 = 40$ (1.s.f)

$97.65 = 100$ (1.s.f)

so $\frac{0.526 \times 39.6^2}{\sqrt{97.65}} = \frac{0.5 \times 40^2}{\sqrt{100}}$

$= \frac{800}{10} = 80$

Answer 80

Turn over for the next question

7

Do not write outside the box

13 $x : y = 7 : 4$

$x + y = 88$

Work out the value of $x - y$

[3 marks]

$x : y = 7 : 4$

$7 + 4 = 11$

$88 \div 11 = 8$

$x \rightarrow 7 \times 8 = 56$

$y \rightarrow 4 \times 8 = 32$

$x - y = 56 - 32 = 24$

Answer 24

Do not write outside the box

14

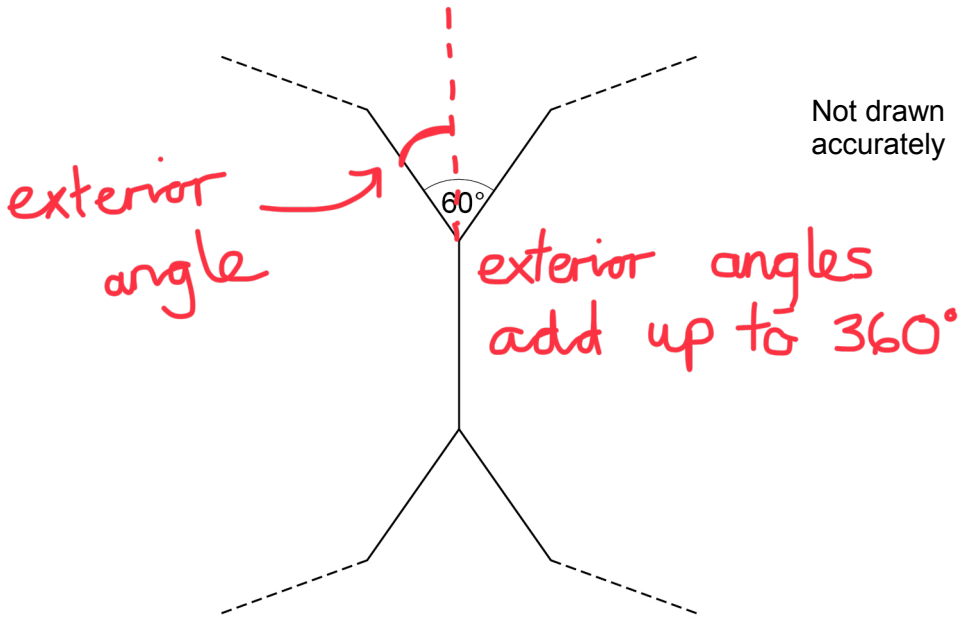

Two congruent regular polygons are joined together.

Not drawn accurately

Work out the number of sides on each polygon.

[3 marks]

exterior angle of 1 polygon $= \frac{60}{2}$

$= 30°$

$\frac{360}{30} = 12$

Answer 12 sides

Turn over for the next question

6

Do not write outside the box

15

Meal Deal

Choose one sandwich, one drink and one snack

There are

7 different sandwiches

5 different drinks

and

3 different snacks.

15 (a) How many different Meal Deal combinations are there?

[2 marks]

$7 \times 5 \times 3 = 105$

Answer 105

15 (b) Two of the sandwiches have cheese in them.

Three of the drinks are fizzy.

Eva picks a Meal Deal at random.

Work out the probability that the sandwich has cheese in it **and** the drink is fizzy.

Give your answer as a fraction.

[2 marks]

probability a sandwich has cheese $= \frac{2}{7}$

probability a drink is fizzy $= \frac{3}{5}$

$\frac{2}{7} \times \frac{3}{5} = \frac{6}{35}$

Answer $\frac{6}{35}$

Do not write outside the box

16

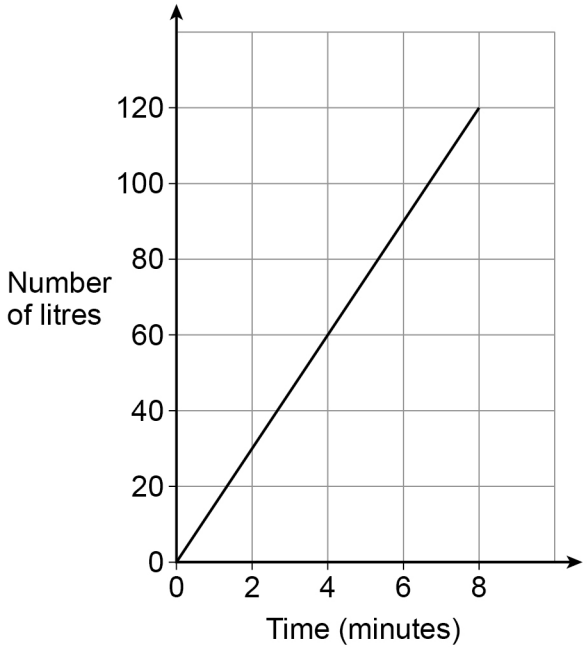

Water is poured into a tank.

The graph shows the number of litres of water in the tank.

gradient $= \frac{\Delta y}{\Delta x}$

How much water is poured into the tank each minute?

Circle your answer.

$\frac{120}{8} = 15$

[1 mark]

1.5 litres 15 litres 30 litres 120 litres

Turn over for the next question

5

Do not write outside the box

17 A and B are **similar** solids.

Solid	length (cm)
A	l
B	$2l$

Alex says,

"The volume of B is double the volume of A because the length of B is double the length of A."

Is he correct?

Tick a box.

Yes ☐ No ☑

Give a reason for your answer.

[1 mark]

because the volume scale factor is $2^3 = 8$ and not 2 (double.)
The volume of B is 8 × larger.

18 Circle the **two** roots of $(2x + 3)(5x - 2) = 0$

[1 mark]

$-\frac{3}{2}$ $-\frac{2}{5}$ $\frac{2}{5}$ $\frac{3}{2}$

$2x + 3 = 0$
$2x = -3$
$x = \frac{-3}{2}$

$5x - 2 = 0$
$5x = 2$
$x = \frac{2}{5}$

Do not write outside the box

19

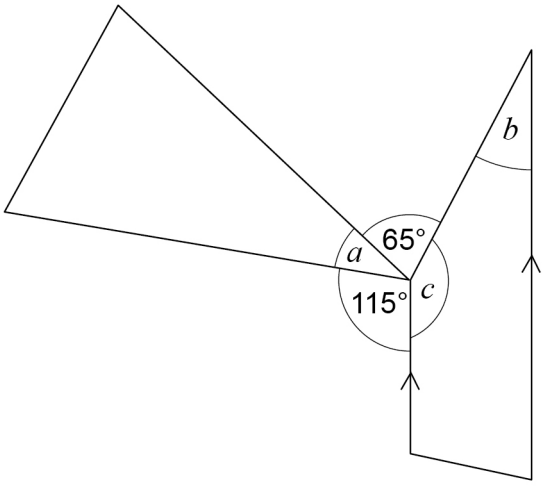

The diagram shows a triangle and a trapezium.

Not drawn accurately

Prove that $a = b$

[3 marks]

sum of angles at a point equals 360°

$a + 65 + c + 115 = 360$

$a + c = 360 - (65 + 115)$

$a + c = 180°$

interior angles equal 180°

$b + c = 180°$

hence $c \longrightarrow \cancel{180} - b = \cancel{180} - a$

$a = b$

Turn over for the next question

5

Do not write outside the box

20 In one month, the number of hours of exercise taken by 10 people are

4 7 2 8 6 5 1 82 3 9

Which is the appropriate average to use in this situation?

Tick a box.

☐ Mean ☑ Median ☐ Mode

Give one reason for each of the other two averages as to why they are **not** appropriate.

[2 marks]

Reason 1 cannot use the mode because all the numbers are different.

Reason 2 mean is not appropriate because 82 is much longer than the other numbers, so the mean would be skewed.

Do not write outside the box

21

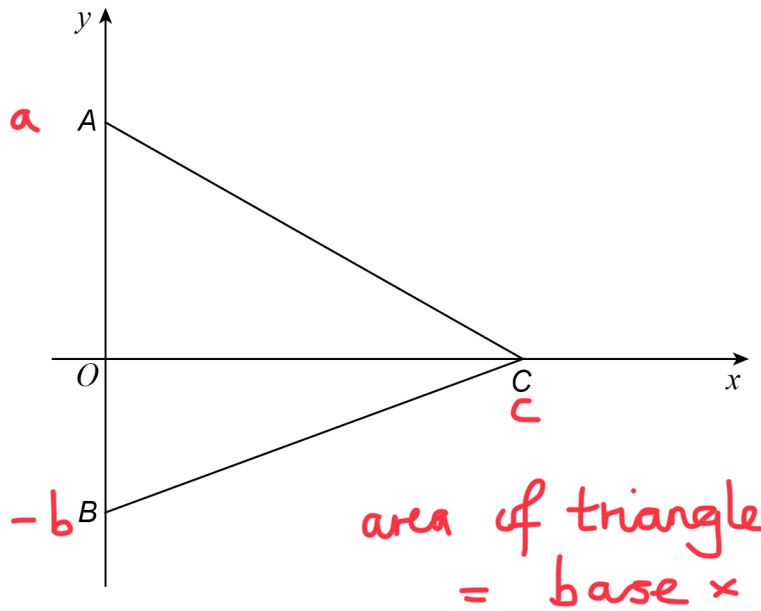

A, *B* and *C* are points on the axes as shown.

Not drawn accurately

area of triangle $= \dfrac{\text{base} \times \text{height}}{2}$

The area of triangle *ABC* is 28 square units.

Work out possible coordinates for *A*, *B* and *C*.

[2 marks]

$\dfrac{(a+b) \times c}{2} = 28$

$(a+b) \times c = 56$

e.g. $8 \times 7 = 56$

$8 = 6 + 2$

$a = 6$
$b = 2$
$c = 7$

A (0 , 6) *B* (0 , −2) *C* (7 , 0)

Turn over for the next question

4

Do not write outside the box

22 Here is some information about the miles per gallon of 60 cars.

Miles per gallon, x	**Frequency**
$40 < x \leqslant 50$	6
$50 < x \leqslant 60$	16
$60 < x \leqslant 70$	28
$70 < x \leqslant 80$	10

frequency	cumulative frequency
6	6
16	22
28	50
10	60

22 (a) Draw a cumulative frequency graph.

[3 marks]

(a)

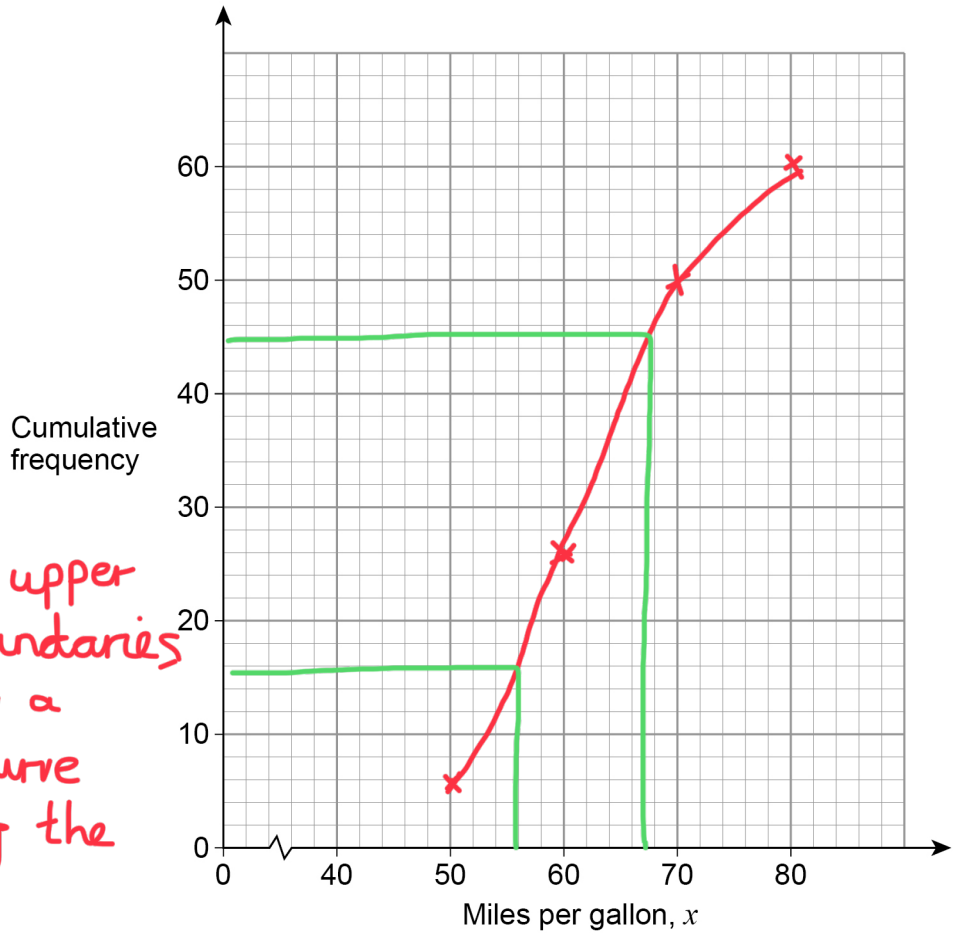

plot at upper class boundaries and draw a smooth curve connecting the points

Do not write outside the box

22 (b) Use the graph to work out the interquartile range.

[2 marks]

$Q_1 = \frac{1}{4} \times 60 = \frac{60}{4} = 15$

$x = 55$

$Q_3 = \frac{3}{4} \times 60 = 3 \times 15 = 45$

$x = 68$

Answer 13 miles per gallon

interequartile range $= 68 - 55 = 13$

23 The equation of a curve is $y = (x + 3)^2 + 5$

Circle the coordinates of the turning point.

[1 mark]

(5, 3) (5, –3) (3, 5) (–3, 5)

$y = (x+3)^2 + 5$

$(x+p)^2 + q$

$(-p, q)$ is turning point

Turn over for the next question

6

Do not write outside the box

24

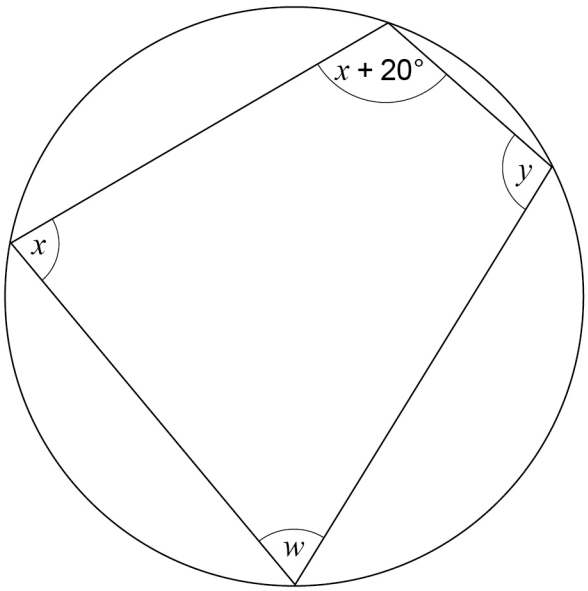

Here is a cyclic quadrilateral.

Not drawn accurately

$x : y = 5 : 7$

Work out the size of angle w.

[4 marks]

$x : y = 5 : 7$

$7x = 5y$

$x = \frac{5}{7}y$

$x + y = 180°$

$\frac{5}{7}y + y = 180$

$\frac{5}{7}y + \frac{7}{7}y = 180$

$\frac{12}{7}y = 180$ $y = 105°$

$x = 180 - 105 = 75°$

Answer 85 degrees

$180 = x + 20 + w$

$180 = 75 + 20 + w$

$180 = 95 + w$

$w = 85°$

Do not write outside the box

25 15 machines work at the same rate.

Together, the 15 machines can complete an order in 8 hours.

3 of the machines break down after working for 6 hours.

The other machines carry on working until the order is complete.

In total, how many hours does **each** of the other machines work?

[3 marks]

15 × 8 = 120 hours in total

3 break after 6 hours : 3×6=18

120 - 18 = 102

$\frac{102}{12}$ = 8.5 hours

Answer 8.5 hours

Turn over for the next question

7

Do not write outside the box

26 (a) $0.\dot{7} = \frac{7}{9}$

Use this fact to show that $0.0\dot{7} = \frac{7}{90}$

[1 mark]

$0.0\dot{7} = 0.\dot{7} \div 10$

so, $0.0\dot{7} = \frac{0.\dot{7}}{10} = \frac{7}{9 \times 10} = \frac{7}{90}$

26 (b) Using part (a) or otherwise, convert $0.2\dot{7}$ to a fraction.

Give your answer in its simplest form.

[3 marks]

$0.2\dot{7} = 0.2 + 0.0\dot{7}$

$= \frac{1}{5} + \frac{7}{90}$

$= \frac{18}{90} + \frac{7}{90} = \frac{25}{90} = \frac{5}{18}$

Answer $\frac{5}{18}$

Do not write outside the box

27 There are 11 pens in a box.

8 are black and 3 are red.

Two pens are taken out at random **without** replacement.

Work out the probability that the two pens are the **same** colour.

[4 marks]

same colour :

① black and black $= \frac{8}{11} \times \frac{7}{10} = \frac{56}{110}$

② red and red $= \frac{3}{11} \times \frac{2}{10} = \frac{6}{110}$

probability they are the same colour : $\frac{56}{110} + \frac{6}{110} = \frac{62}{110} = \frac{31}{55}$

(pens are not replaced, so the total number of pens and the number of black pens both decrease by 1)

Answer $\frac{31}{55}$

8

Turn over ▶

Do not write outside the box

28

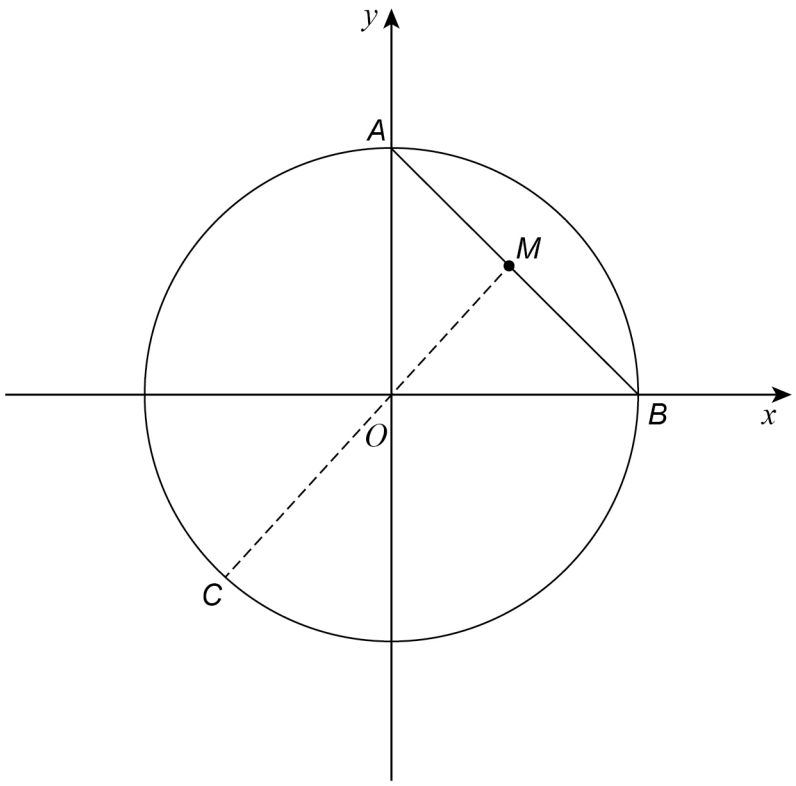

A, B and *C* are points on the circle $x^2 + y^2 = 36$ as shown.

A is on the y-axis.

B is on the x-axis.

M is the midpoint of *AB*.

COM is a straight line.

28 (a) Show that the coordinates of *A* are (0, 6)

[1 mark]

radius $= \sqrt{36} = 6$
so A is at (0, 6)

28 (b) Work out the coordinates of *B*.

[1 mark]

B is on the positive x-axis
so (6, 0)

Answer (6 , 0)

Do not write outside the box

28 (c) Show that the equation of the straight line passing through C, O and M is $y = x$

[2 marks]

midpoint of AB: $\left(\frac{6+0}{2}, \frac{6+0}{2}\right) = (3,3)$

gradient of OM = gradient of OC

$= \frac{3-0}{3-0} = 1$

goes through the origin, so y-intercept is 0,

hence $y = x$.

28 (d) Work out the coordinates of C.

Give your answers in surd form.

[3 marks]

C is on the line $y = x$, so the x-coordinate is the same as the y-coordinate.

$x^2 + x^2 = 36$

$2x^2 = 36$

$x = -\sqrt{18}$

negative value because x and y are negative in this quadrant.

Answer ($-\sqrt{18}$, $-\sqrt{18}$)

so $y = -\sqrt{18}$

Turn over for the next question

7

Do not write outside the box

29

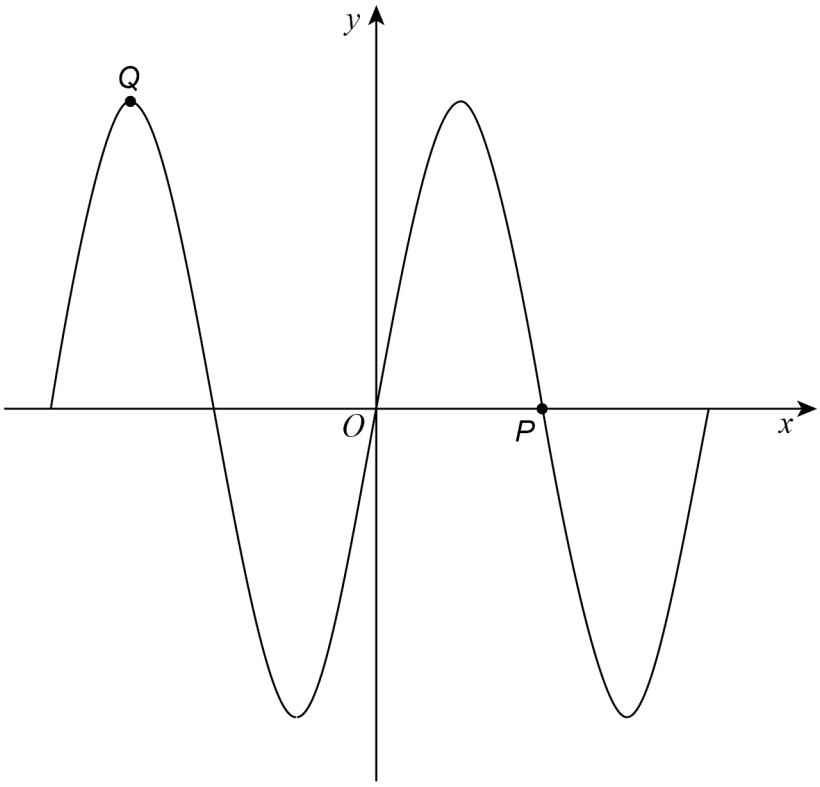

Here is a sketch of $y = \sin x°$ for $-360 \leqslant x \leqslant 360$

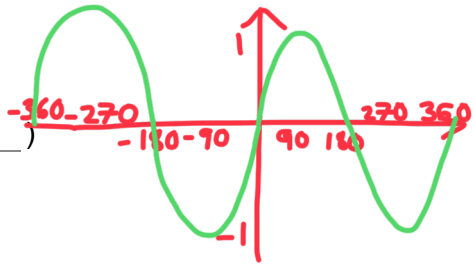

graph of sinx

29 (a) Write down the coordinates of *P*.

[1 mark]

Answer (180 , 0)

29 (b) Write down the coordinates of *Q*.

[1 mark]

Answer (−270 , 1)

Do not write outside the box

30 (a) Work out the value of $81^{-\frac{1}{4}}$

[2 marks]

$81^{-\frac{1}{4}} = \frac{1}{81^{1/4}} = \frac{1}{\sqrt[4]{81}}$

$\sqrt[4]{81} = 3$ so $\frac{1}{\sqrt[4]{81}} = \frac{1}{3}$

Answer $\frac{1}{3}$

30 (b) Write 16×8^{2x} as a power of 2 in terms of x.

[3 marks]

$16 = 2 \times 2 \times 2 \times 2 = 2^4$

$8 = 2 \times 2 \times 2 = 2^3$

$2^4 \times (2^3)^{2x} = 2^4 \times 2^{6x} = 2^{4+6x}$

Answer 2^{4+6x}

END OF QUESTIONS

7

Do not write outside the box

There are no questions printed on this page

DO NOT WRITE ON THIS PAGE
ANSWER IN THE SPACES PROVIDED

Copyright Information

For confidentiality purposes, from the November 2015 examination series, acknowledgements of third party copyright material will be published in a separate booklet rather than including them on the examination paper or support materials. This booklet is published after each examination series and is available for free download from www.aqa.org.uk after the live examination series.

Permission to reproduce all copyright material has been applied for. In some cases, efforts to contact copyright-holders may have been unsuccessful and AQA will be happy to rectify any omissions of acknowledgements. If you have any queries please contact the Copyright Team, AQA, Stag Hill House, Guildford, GU2 7XJ.

Copyright © 2017 AQA and its licensors. All rights reserved.